Задание 1.

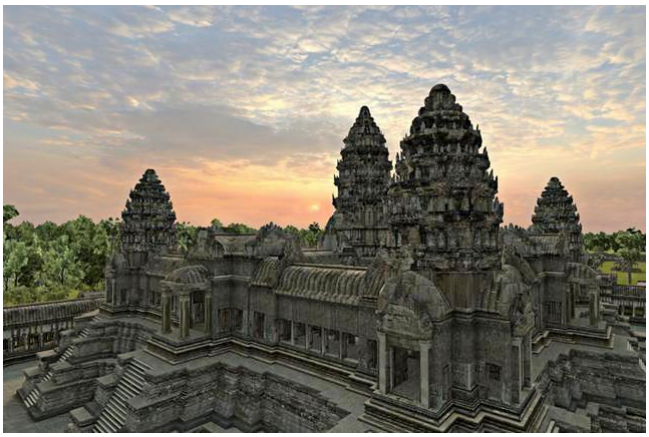

1

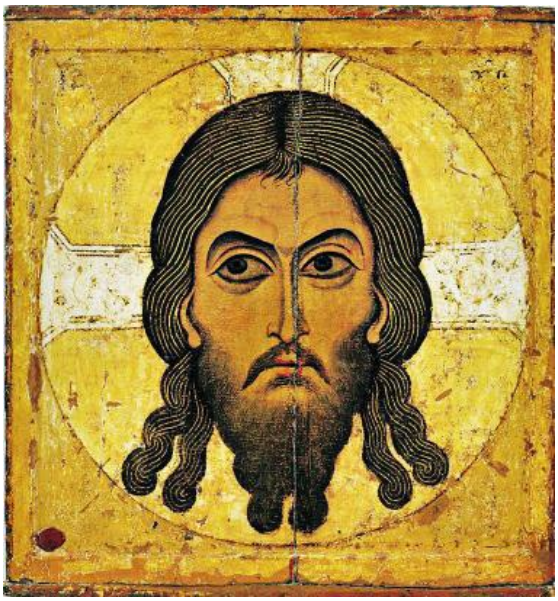

2

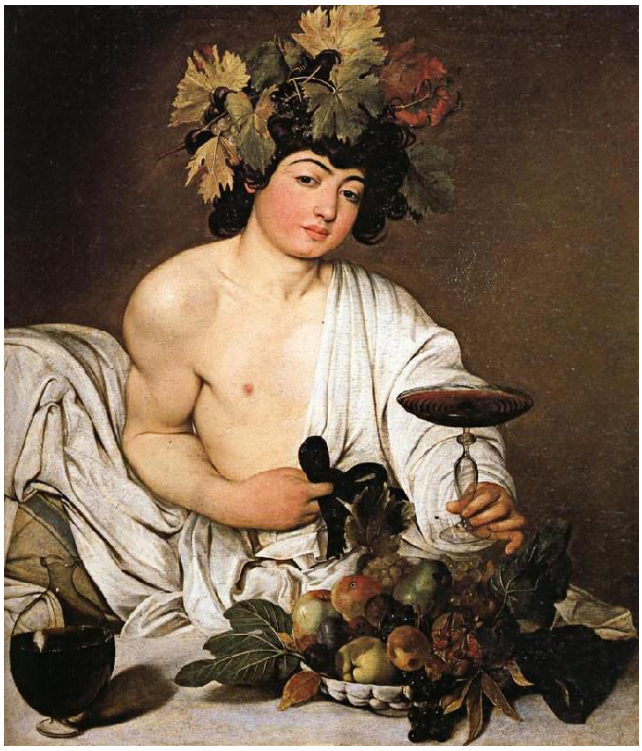

3

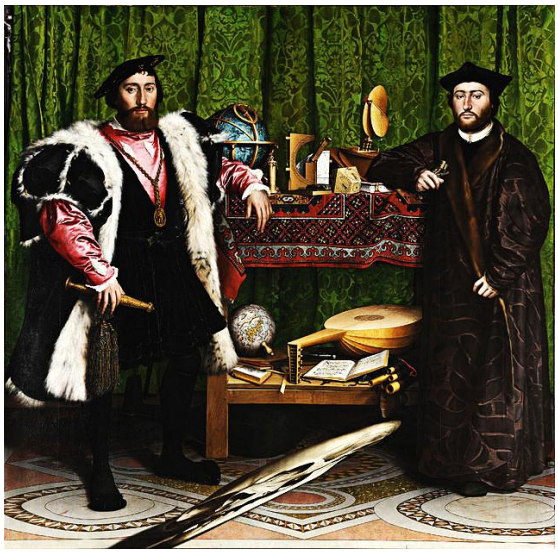

4

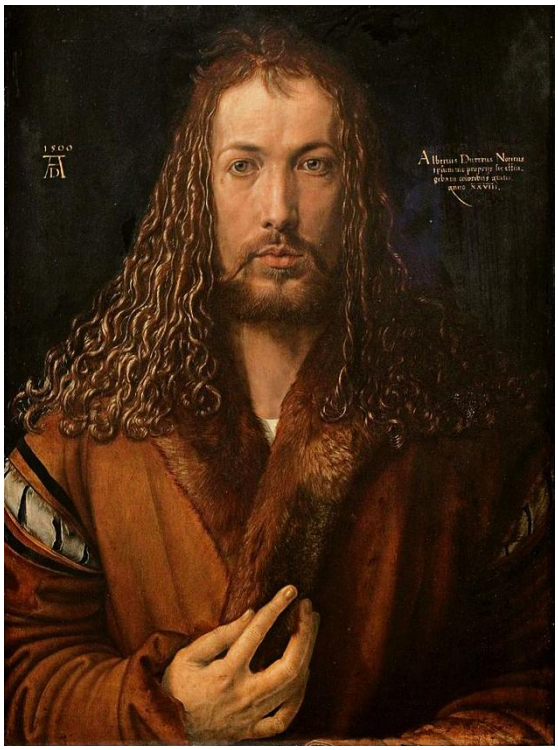
1500
Albertus Durerius Norinus
Ipsammet propriis sic effingo,
colorisque meis ut ipse
agens XXVIII.

6

Задание 2.

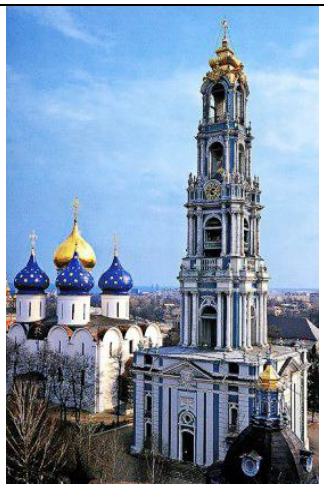 **1**	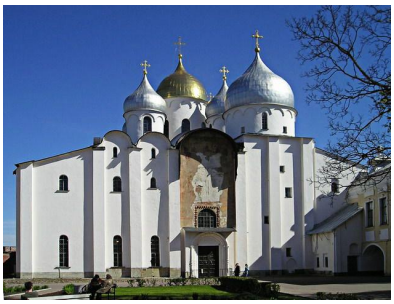 **2**	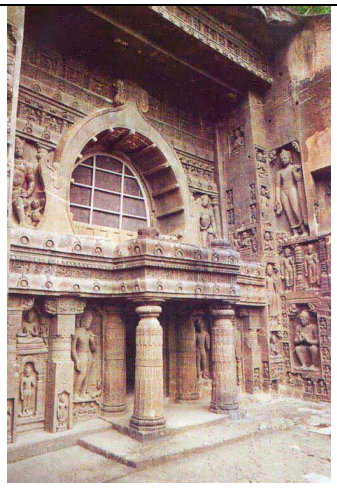 **3**
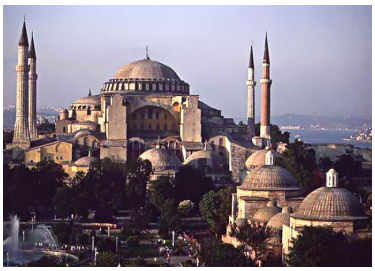 **4**	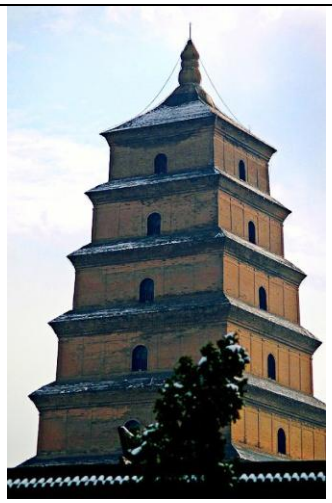 **5**	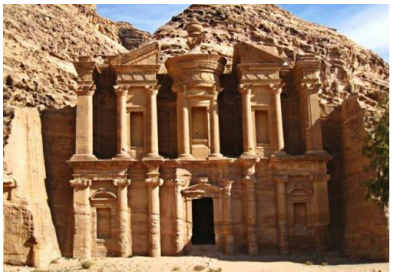 **6**
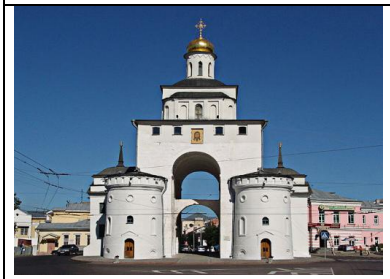 **7**	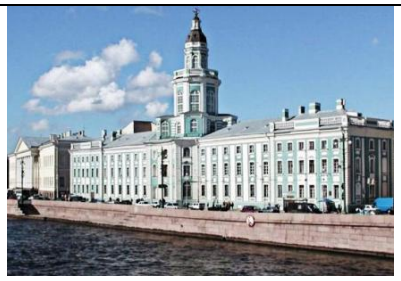 **8**	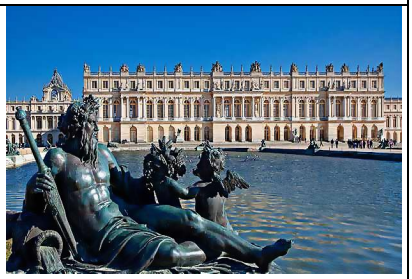 **9**
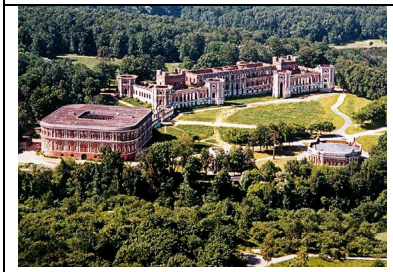 **10**	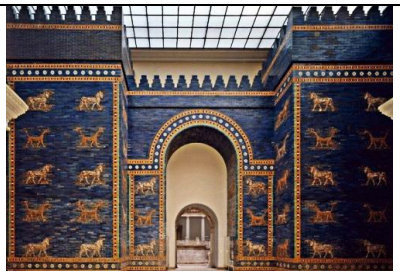 **11**	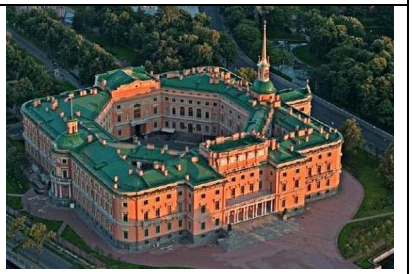 **12**

Задание 5.

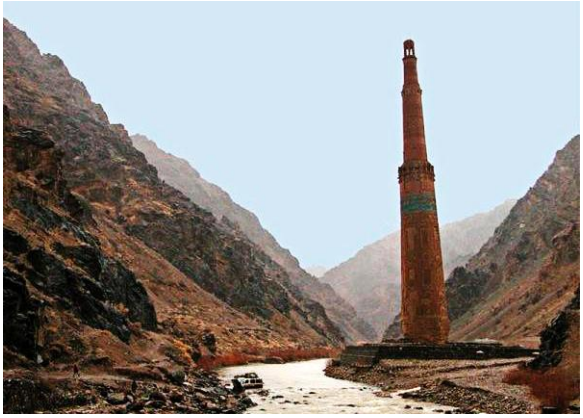

1

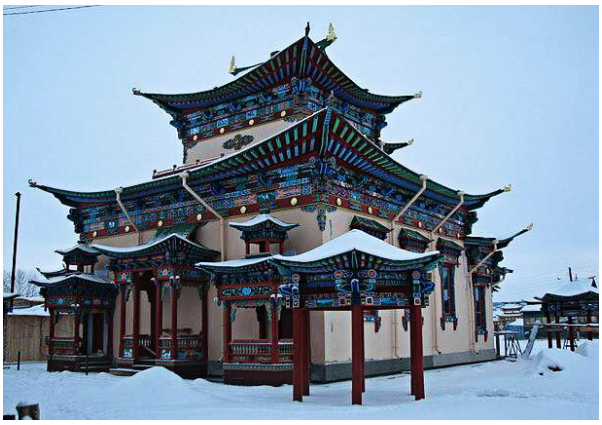

2

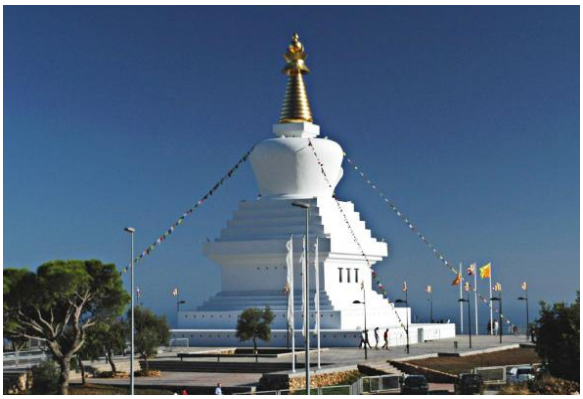

3

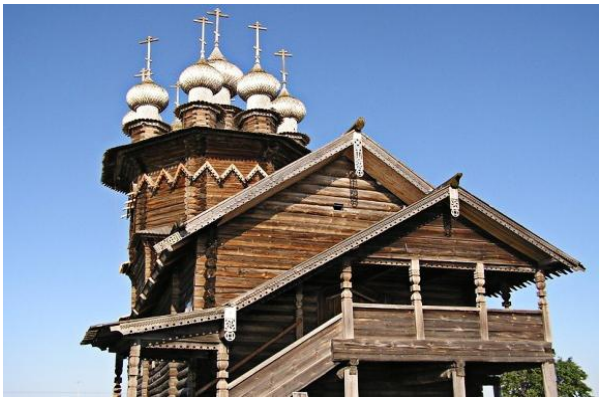

4

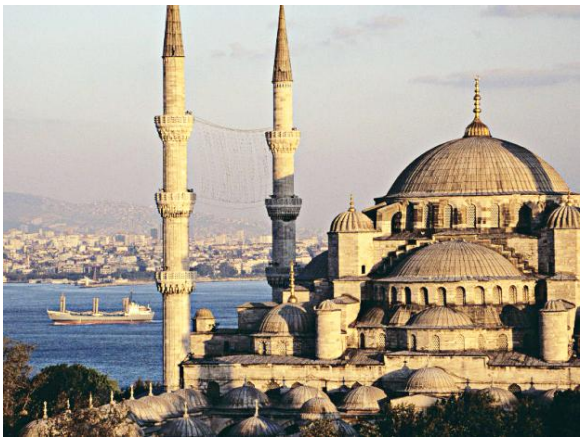

5

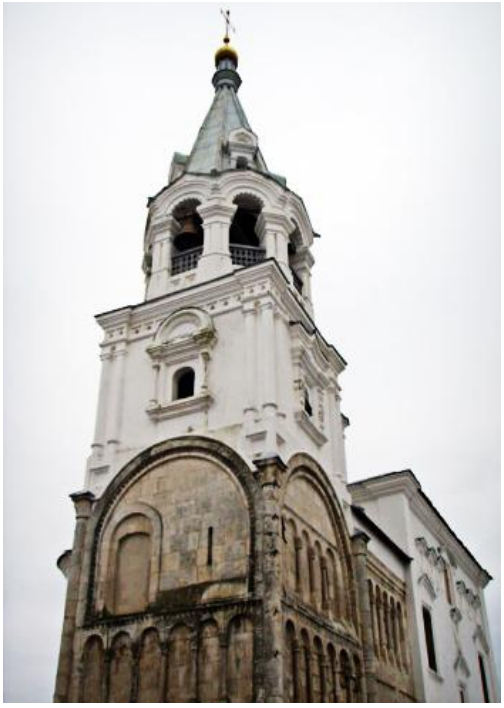

6

Задание 6.

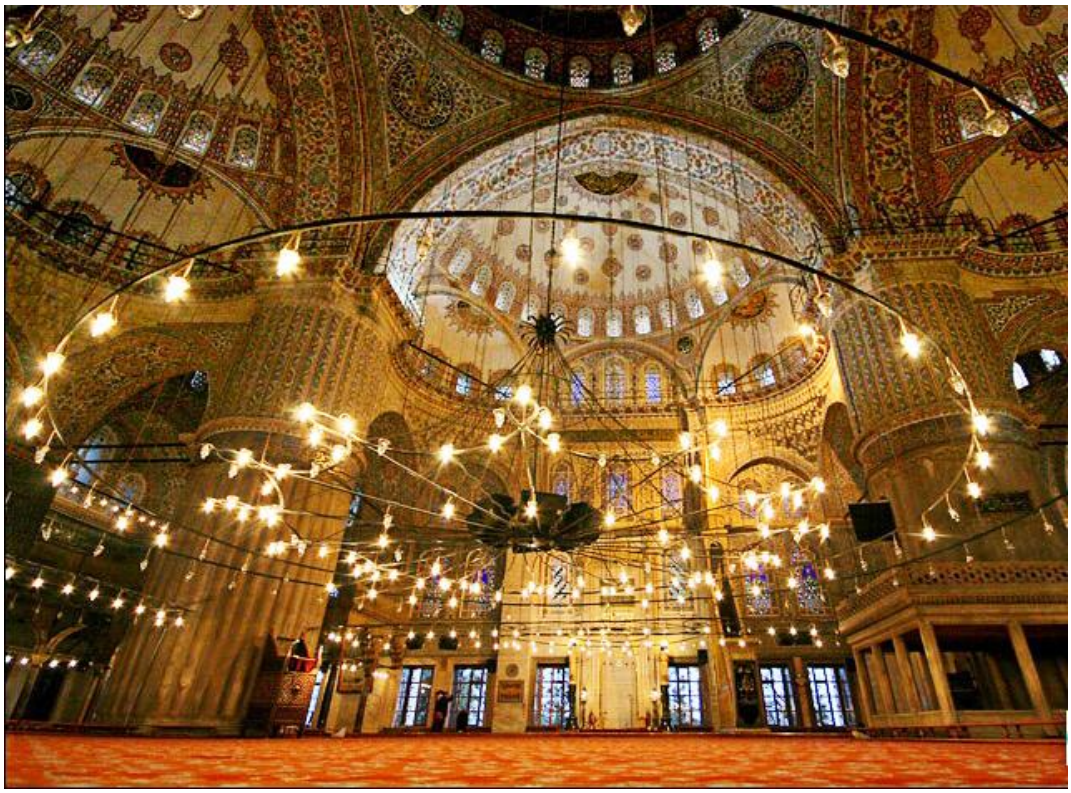

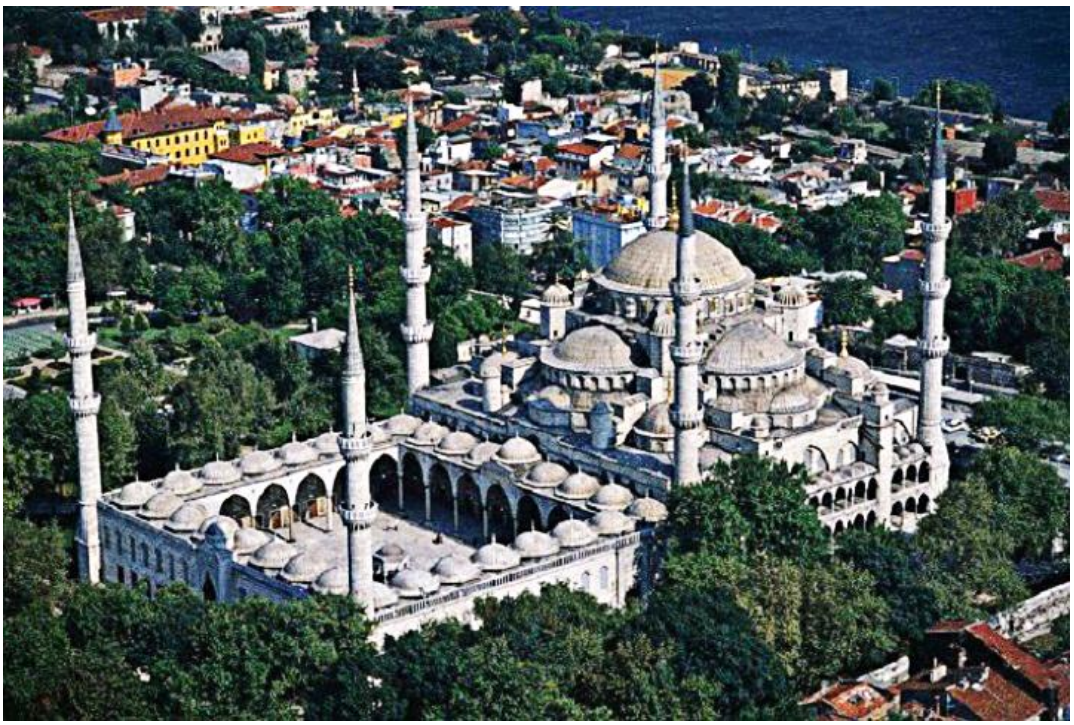

Задание 7.

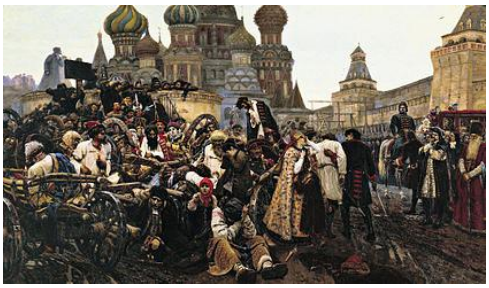

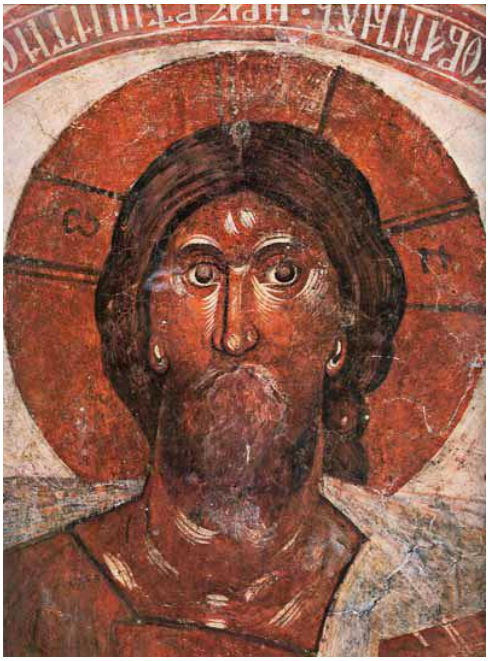

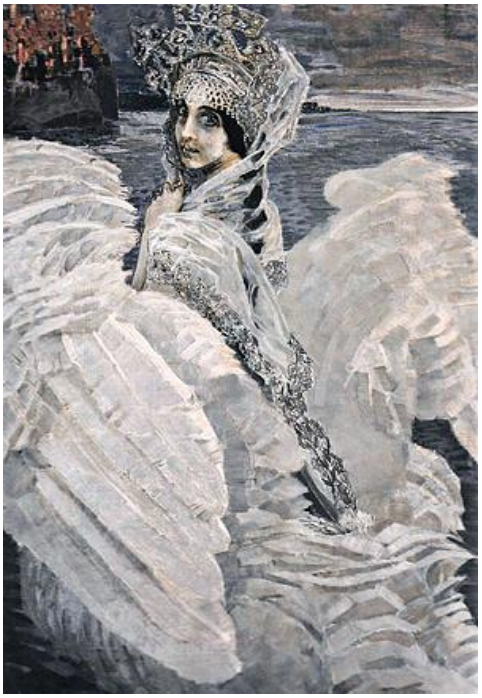

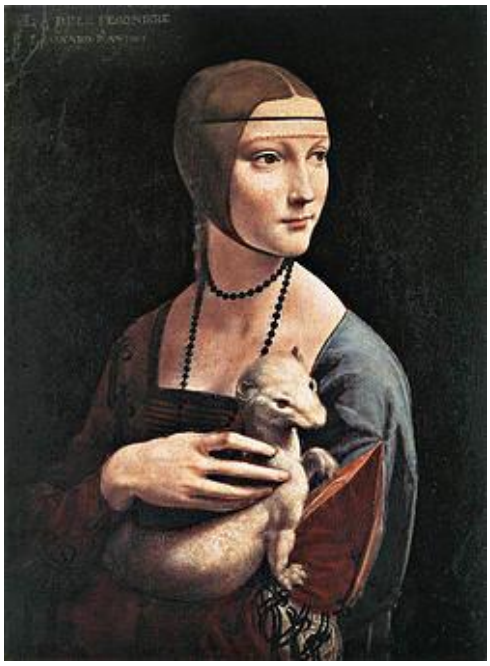

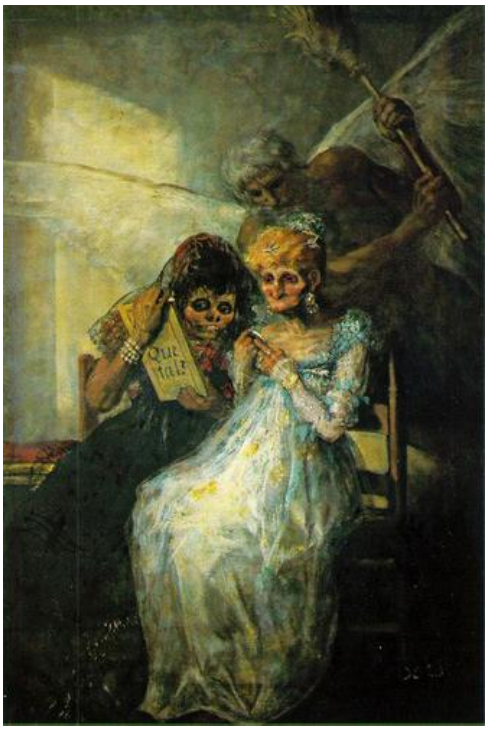
Que tal?

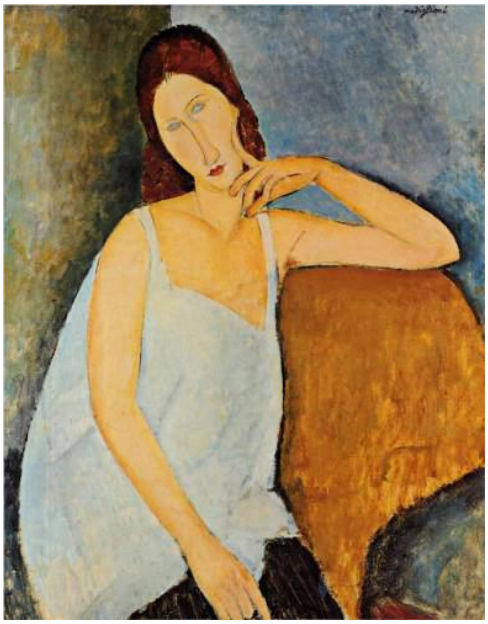